Monetary and Fiscal Policy Interactions

In the figures accompanying each question, illustrate the short-run effects for each monetary and fiscal policy combination using the money market, the loanable funds market, and aggregate supply/aggregate demand (AS/AD) graph. Circle the up or down arrow (or ? for uncertain), and explain the effect of the policies on real gross domestic product (GDP), the price level, unemployment, interest rates, and investment.

1.

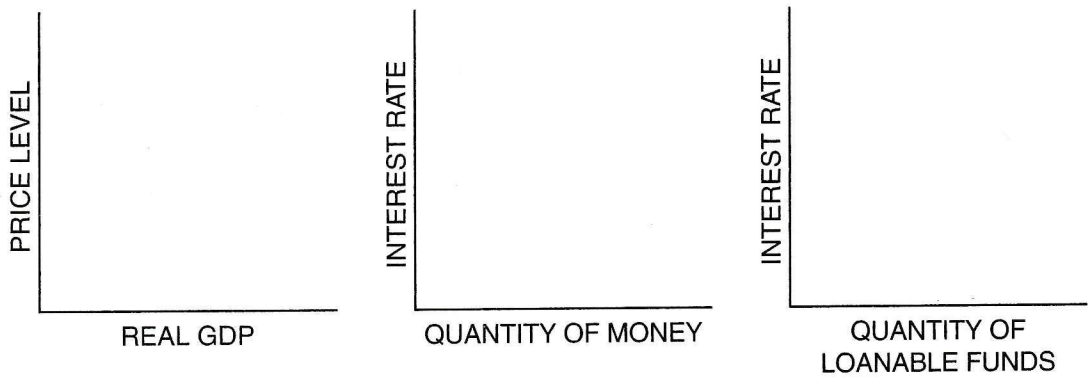

Figure 5-5.1

Expansionary Monetary and Fiscal Policy

The unemployment rate is 10 percent, and the inflation rate is 2 percent. The federal government cuts personal income taxes and increases its spending. The Federal Reserve (the Fed) buys bonds on the open market.

(A) Real GDP ↑ ↓ ? Explain.

(B) The price level ↑ ↓ ? Explain.

(C) Unemployment ↑ ↓ ? Explain.

(D) Interest rates ↑ ↓ ? Explain.

(E) Investment ↑ ↓ ? Explain.

2.

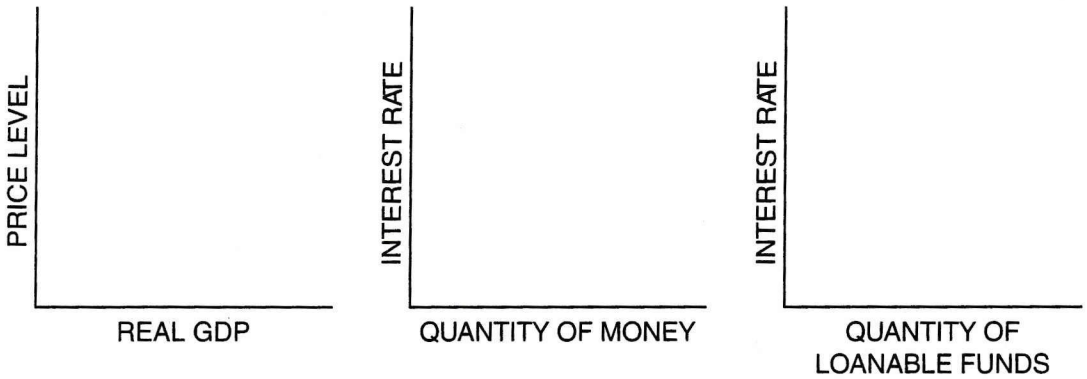

Figure 5-5.2

Contractionary Monetary and Fiscal Policy

The unemployment rate is 6 percent, and the inflation rate is 9 percent. The federal government raises personal income taxes and cuts spending. The Fed sells bonds on the open market.

(A) Real GDP ↑ ↓ ? Explain.

(B) The price level ↑ ↓ ? Explain.

(C) Unemployment ↑ ↓ ? Explain.

(D) Interest rates ↑ ↓ ? Explain.

(E) Investment ↑ ↓ ? Explain.

3.

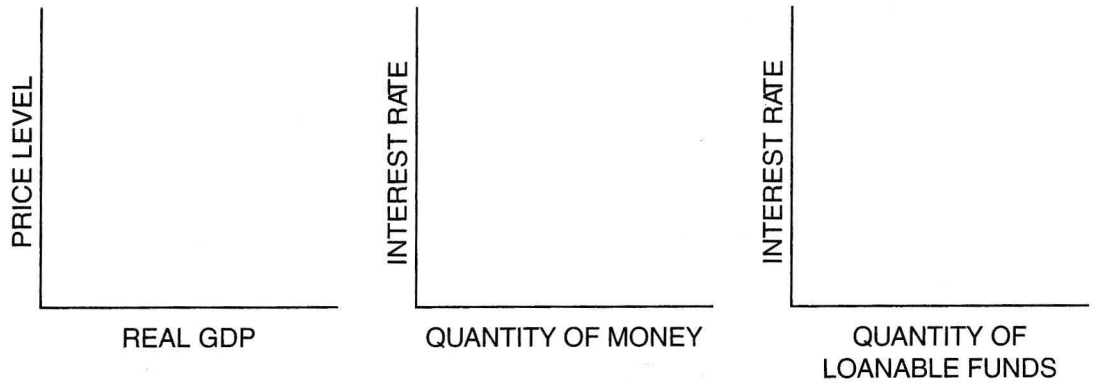

Figure 5-5.3

Contractionary Monetary Policy and Expansionary Fiscal Policy

The unemployment rate is 6 percent, and the inflation rate is 5 percent. The federal government cuts personal income taxes and maintains current spending. The Fed sells bonds on the open market.

(A) Real GDP ↑ ↓ ? Explain.

(B) The price level ↑ ↓ ? Explain.

(C) Unemployment ↑ ↓ ? Explain.

(D) Interest rates ↑ ↓ ? Explain.

(E) Investment ↑ ↓ ? Explain.